# 1.1 Graphs and Models

## Multiple Choice

*Identify the choice that best completes the statement or answers the question.*

____ 1. Which of the following is the correct graph of $y = 2 - x$?

a.

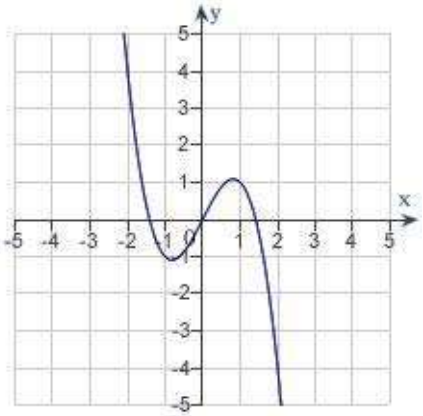

d.

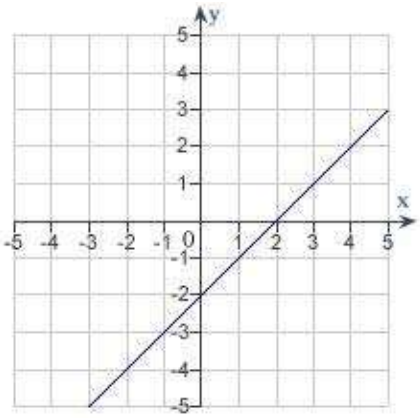

b.

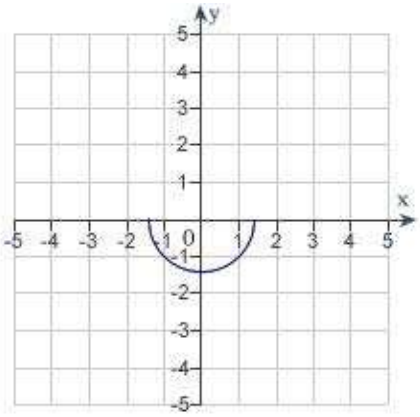

e.

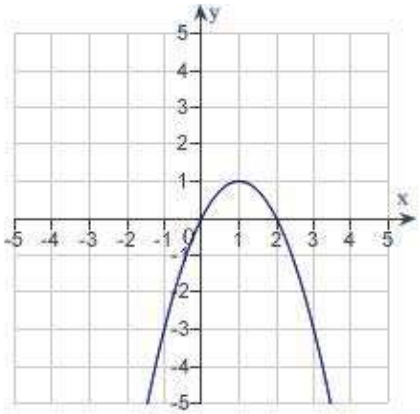

c.

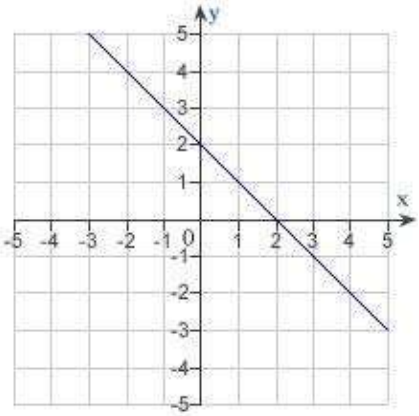

____ 2. Which of the following is the correct graph of $y = -\sqrt{3 - x^2}$ ?

a.

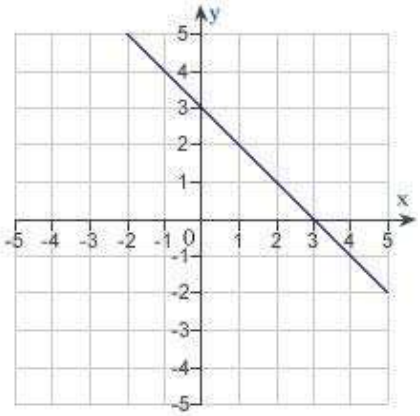


d.

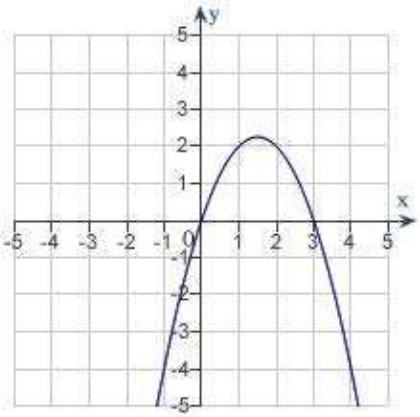


b.

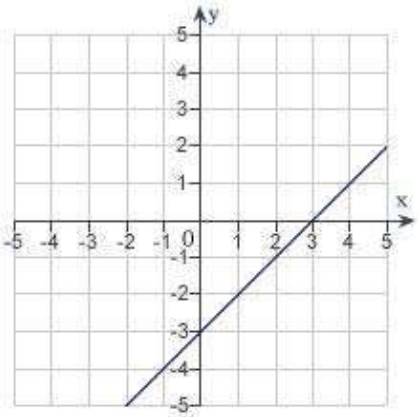


e.

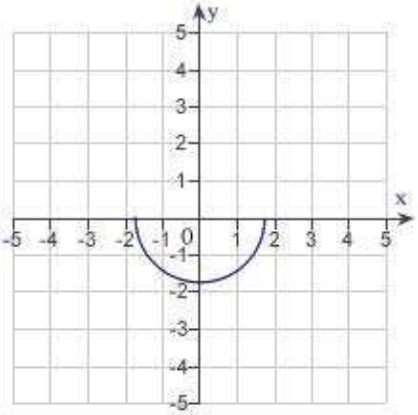


c.

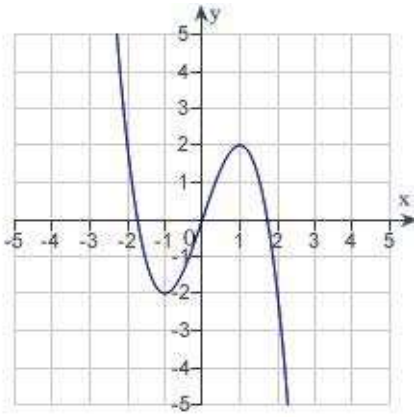

____ 3. Which of the following is the correct graph of $y = 3x - x^2$?

a.

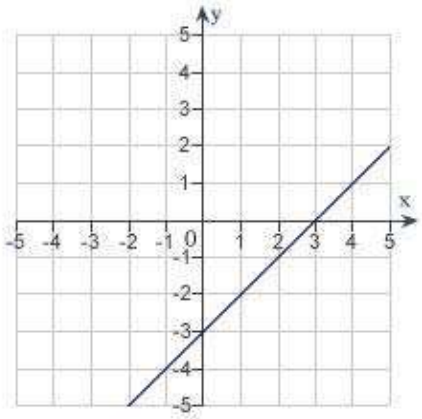


d.

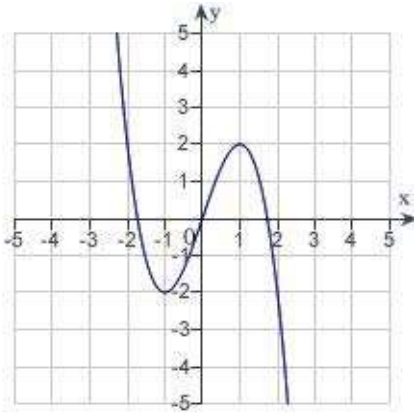


b.

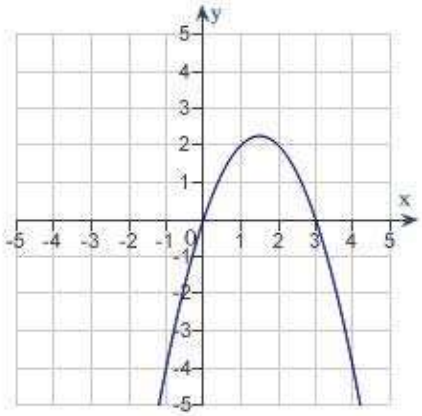


e.

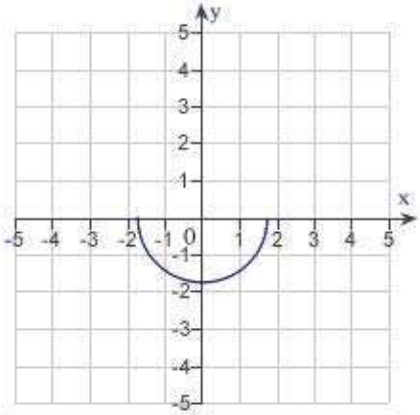


c.

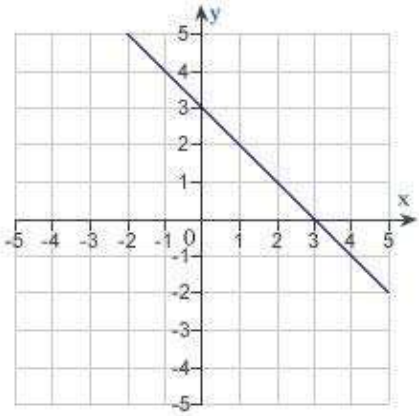

____ 4. Which of the following is the correct graph of $y = x - x^3$?

a.

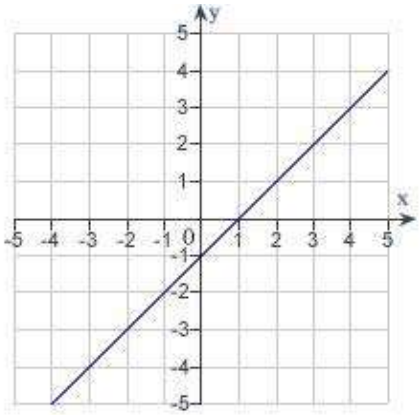


d.

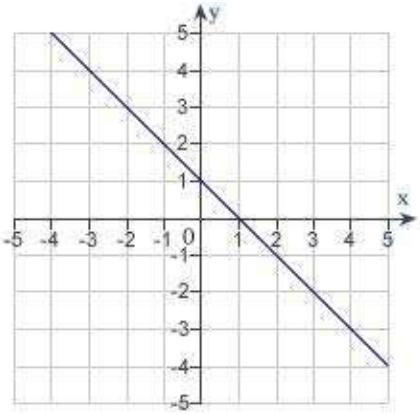


b.

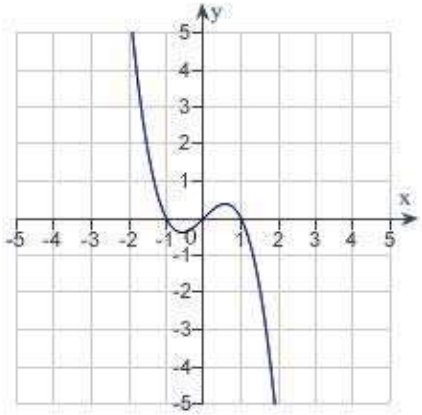


e.

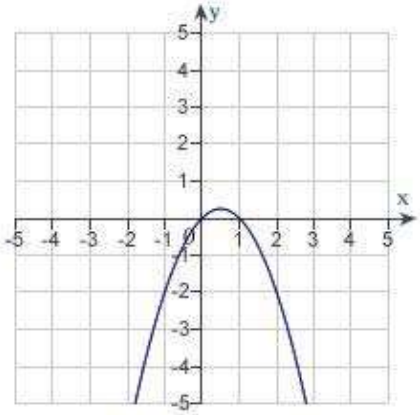


c.

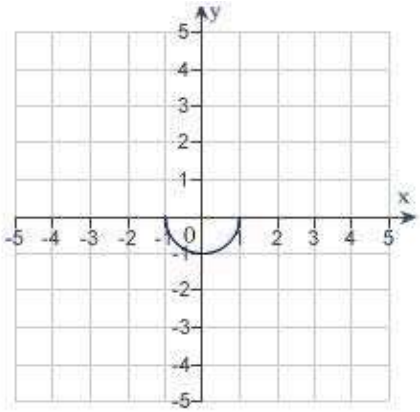